Practice on Enclosed Currents

$$\oint \vec{B} \cdot d\vec{l} = \mu_o I_{enclosed}$$

CheckPoint1a

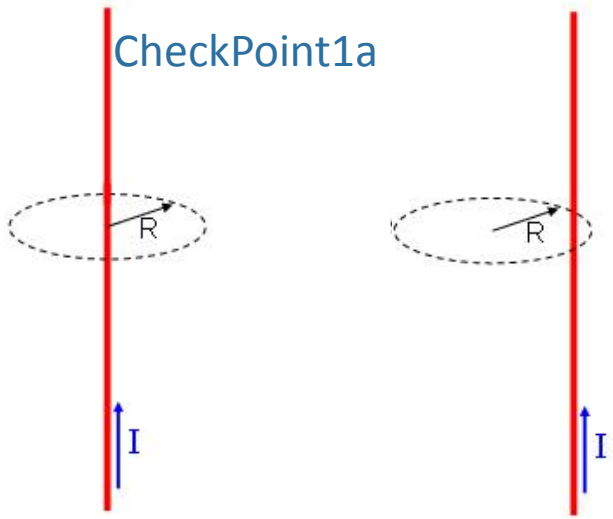

Case 1 $I_{enclosed} = I$

Case 2 $I_{enclosed} = I$

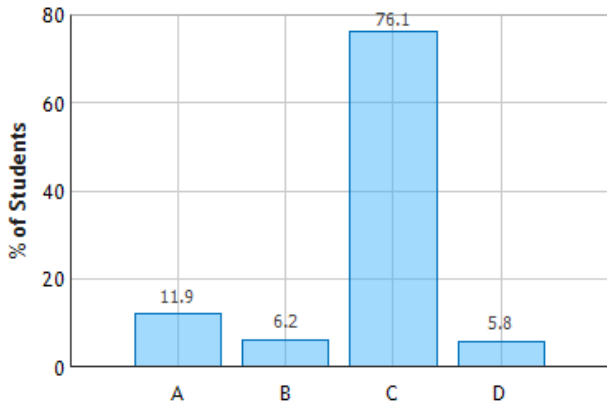

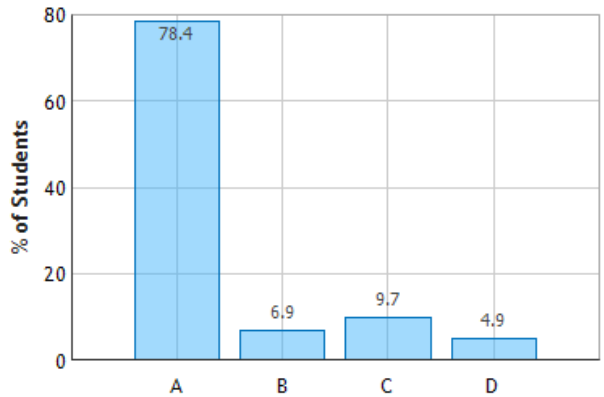

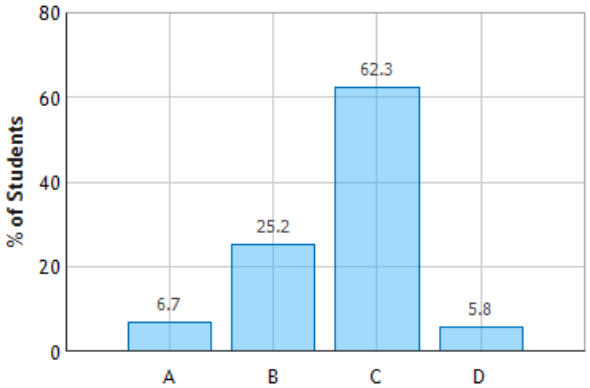

For which loop is ∫**B**·d**l** the greatest?

A. Case 1 ***B.*** Case 2 ***C.*** Same