Calculation

Two parallel horizontal wires are located in the vertical (x,y) plane as shown. Each wire carries a current of $I = 1A$ flowing in the directions shown.

What is the B field at point P?

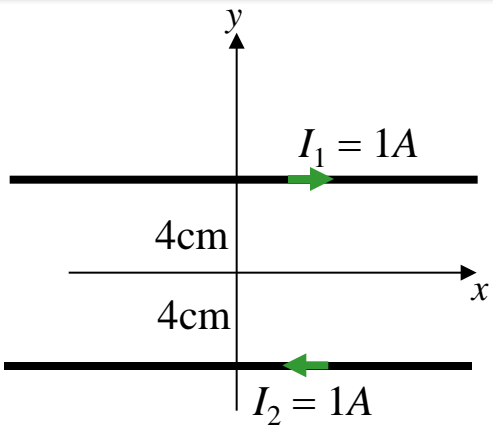

Front view

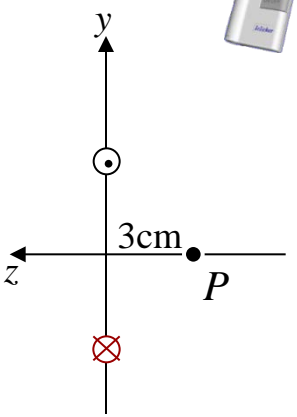

Side view

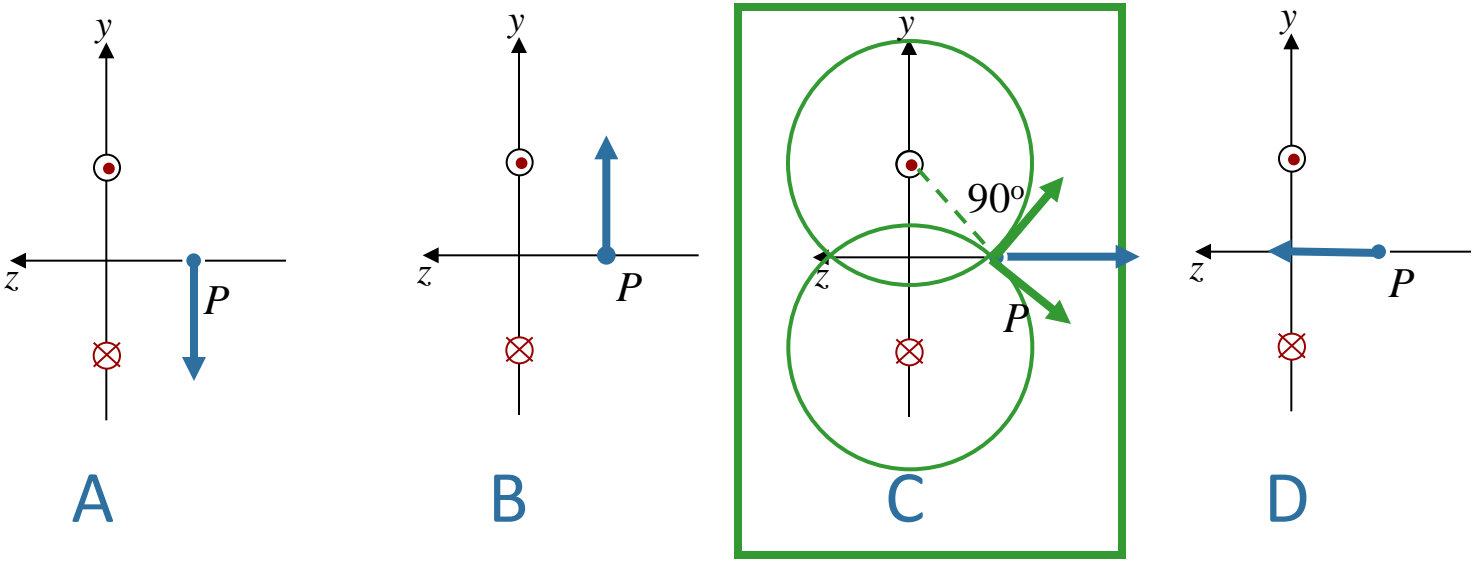

What is the direction of *Magnetic Field* at P?